Nested Loops - Scratch Cat Can Draw

Look at the pictures

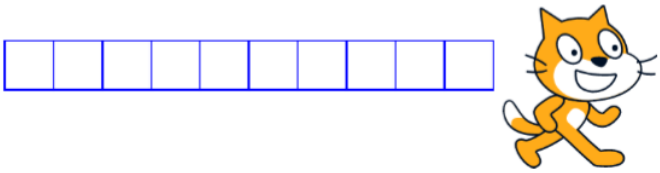

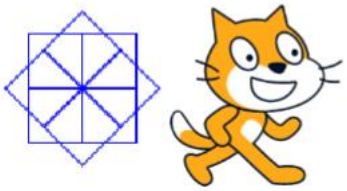

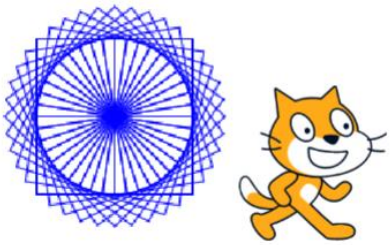

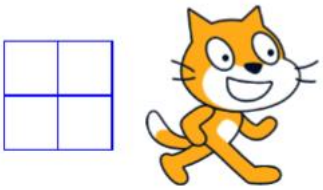

Q. Which of these algorithms matches each picture above?

There is one extra piece of code.
Draw what you think will happen for that one.

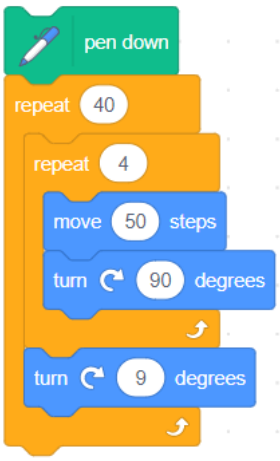

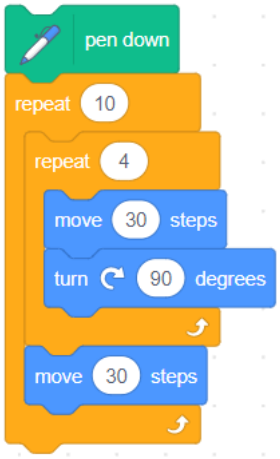

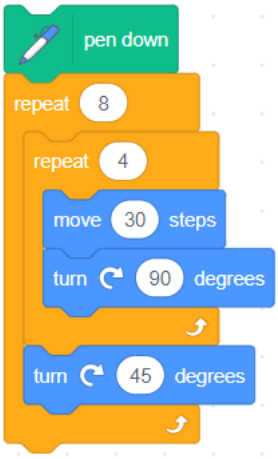

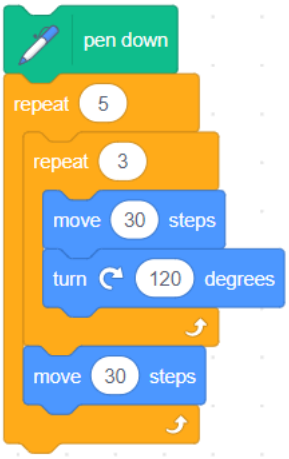

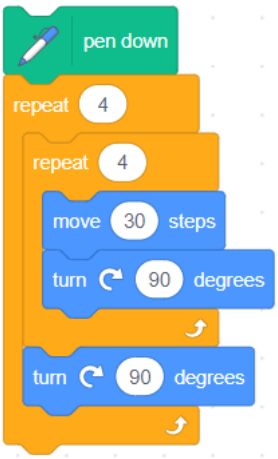